# Model Question 2020
## ZOOLOGY – HONOURS - PRACTICAL
## Seventh Paper (ONLINE)

**Full Marks: 100** **Time – 2 hour**

1. Write only the procedure of quantitative estimation of DNA from a given sample by diphenylamine method. 20
2. Discuss how would you dissect a cockroach, smear the gut content on glass slide, stain and mount the smear. Draw and label a suitable diagram of any one protozoan specimen and identify the same. 10+10=20
3. Identify the following two parasites with scientific name, four distinguishing characters and two clinical importance of each specimen. 7+7=14

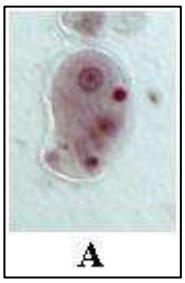
A

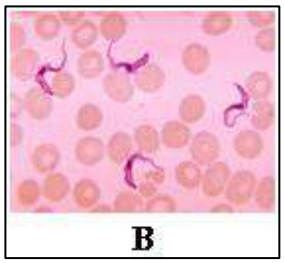
B

4. Identify the specimen with four identifying characters. 6

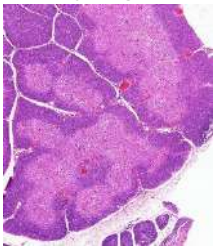

5. Identify two specimens with four identifying characters of each specimen. 10+10= 20

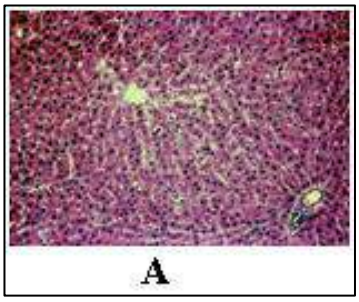
A

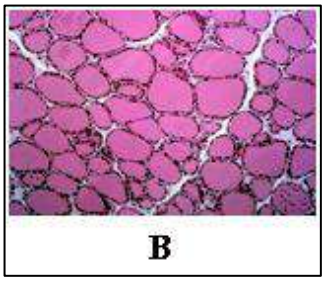
B

6. Write the adaptive characters with its significance and nature of adaptation of the following of the samples provided. 10+10

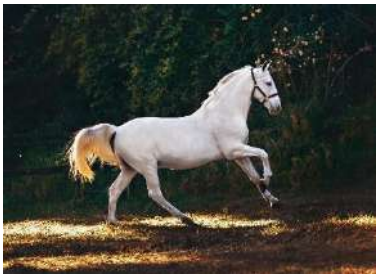
A

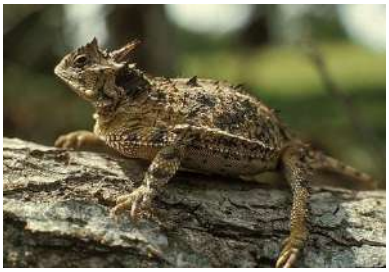
B